Line Notes

Name_____

Directions:

CAN YOU NAME THESE LINE NOTES?

WRITE THE CORRECT ANSWER BELOW THE STAFF.

USE THE KEY IF NECESSARY.

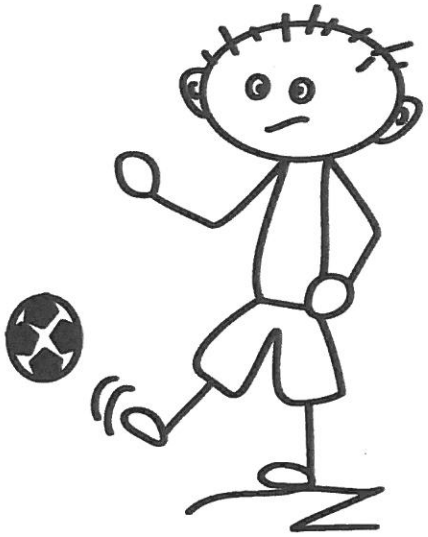

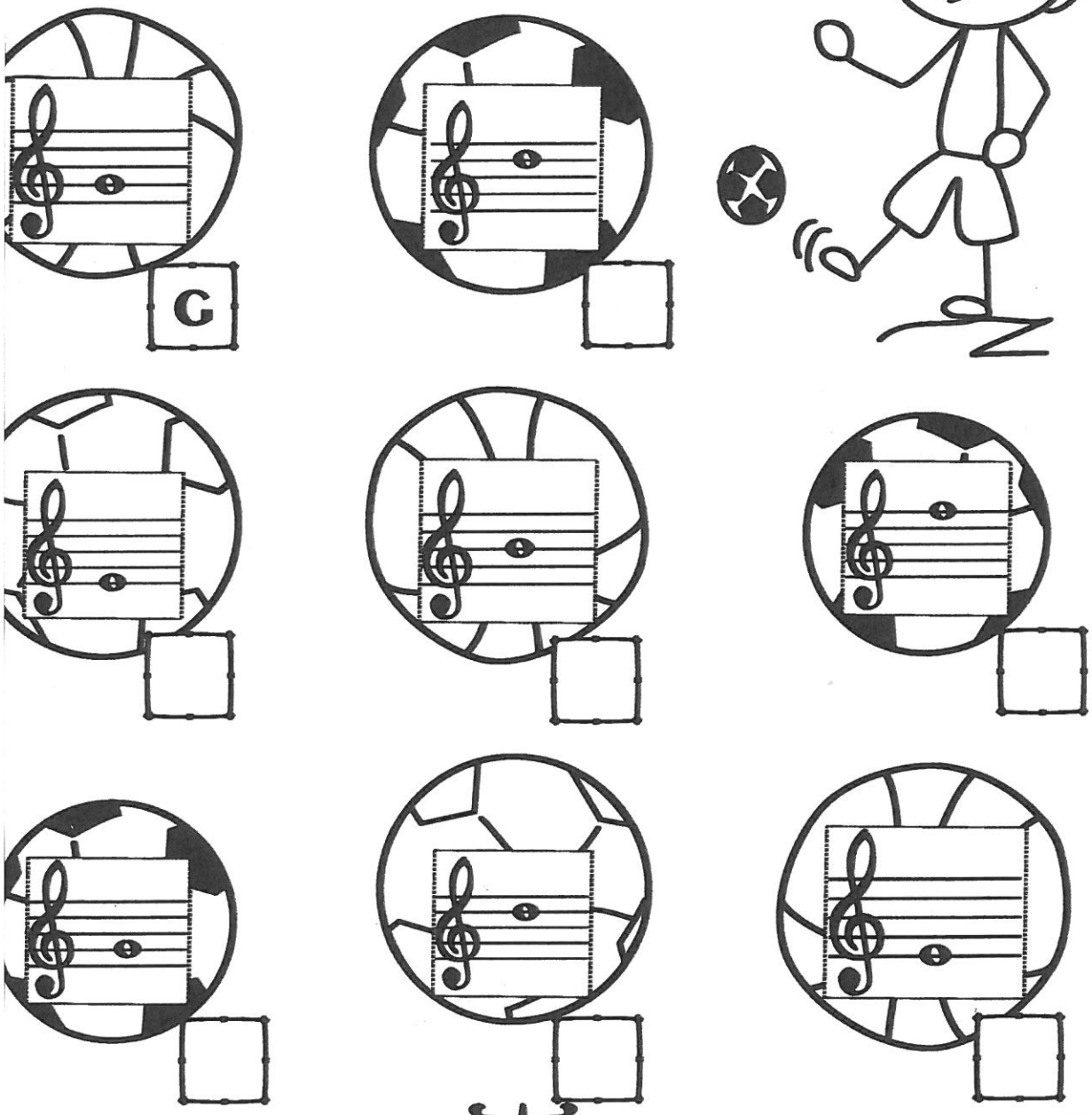

The key

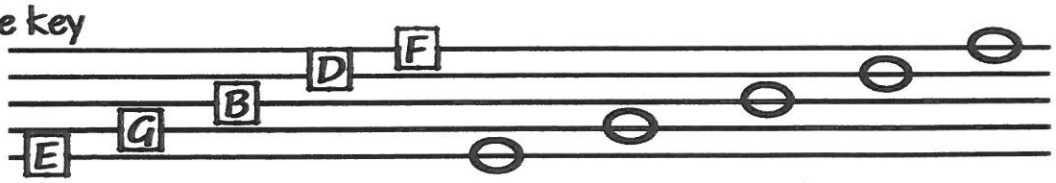

Greetings, Third Graders! Here's a little worksheet to help you review your line and space note names!
Remember-you can go to Quavermusic.com for an assignment, or to use the creatives if you are able to go online!
We miss you-Ms. Brown or Ms. Hodgdon

Copyright © 2017 A.M.Studio

Space Notes

Directions:

Name_____

CAN YOU NAME THESE SPACE NOTES?
WRITE THE CORRECT ANSWER BELOW THE STAFF.
USE THE KEY IF NECESSARY.

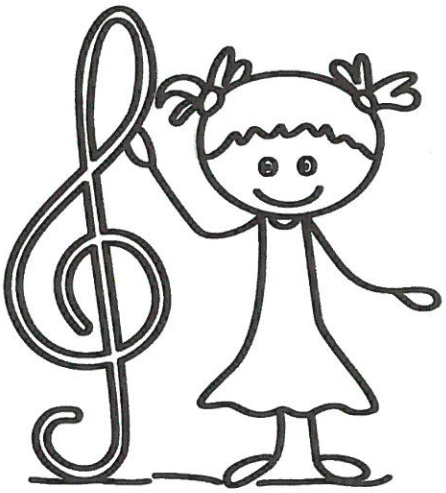

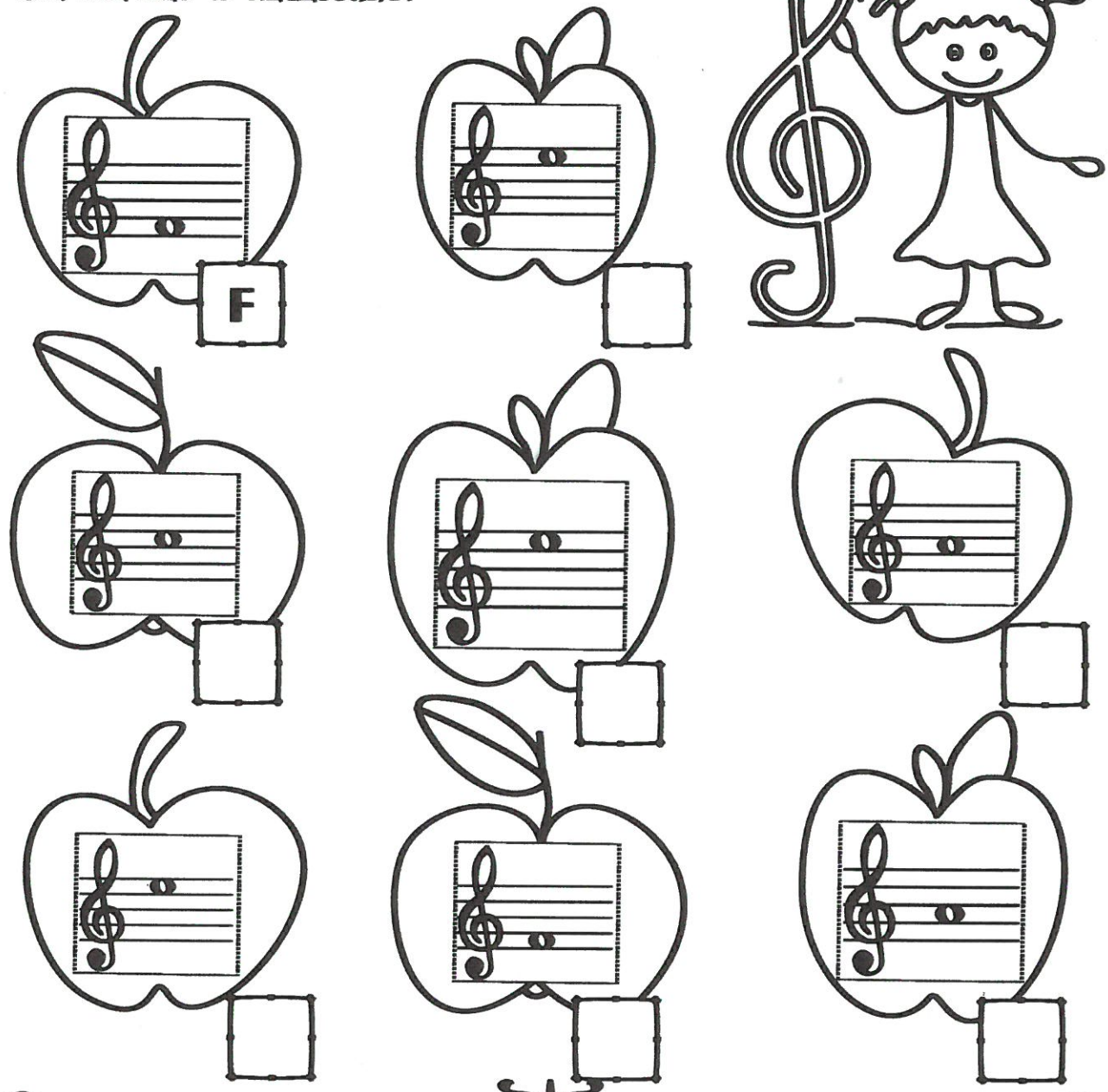

The key

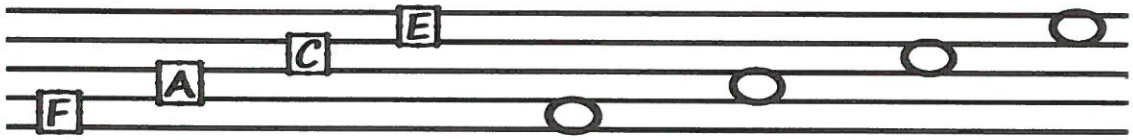

Copyright © 2017 A.M.Studio